Unit 3 TEST Name/Class_____

Use after completing page 21.

1 What kind of rest would you use for a complete measure of rest in $\frac{2}{4}$ or $\frac{3}{4}$ time?_____

2 A dot after a note increases its duration by_____the original value.

3 A curved line joining two notes of the same pitch is a _____.

4 A curved line smoothly connecting two or more notes of different pitch is a_____.

5 Slurs indicate a group of notes to be played in one bow on_____instruments.

Exercises 1–5

8–40

6

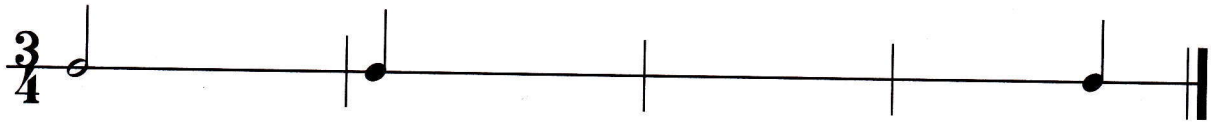

a. Complete the measures by adding one note in each.

b.

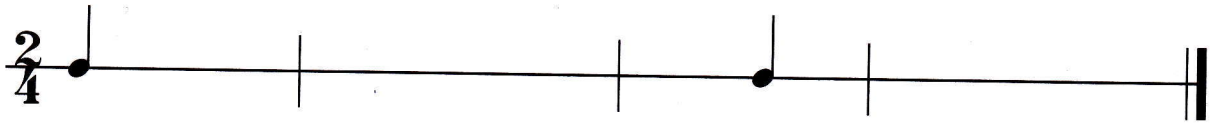

Complete the measures by adding one rest in each.

c.

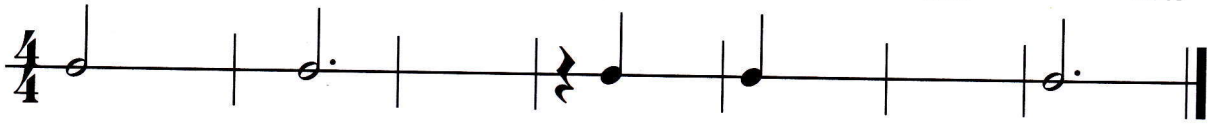

Complete the measures by adding one note or rest in each, as indicated.

Note Rest Note Rest Note Rest Note

2–30

7 Draw one note that equals the value of the tied notes.

a. 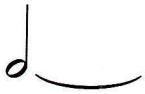 = ____

b. 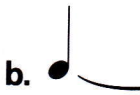 = ____

c. 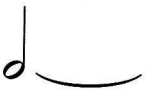 = ____

d. 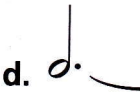 = ____

2–8

8 Add or subtract the rests as indicated, and draw one rest equal to the total number of beats.

a. 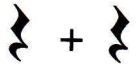 + = ____

b. 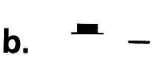 – 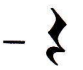 = ____

c. 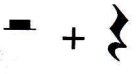 + 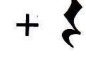 + 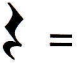 = ____

d. 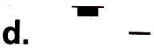 – 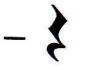 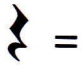 = ____

3–12

9

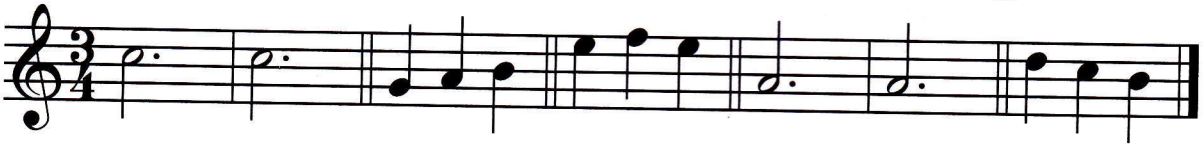

Add a slur or tie in each example and label each with "S" or "T."

a. b. c. d. e.

____ ____ ____ ____ ____

2–10

100

Copyright © MMVI by Alfred Publishing Co., Inc.